Name: _____ Datum: _____

Bündeln: Wie viele sind es?

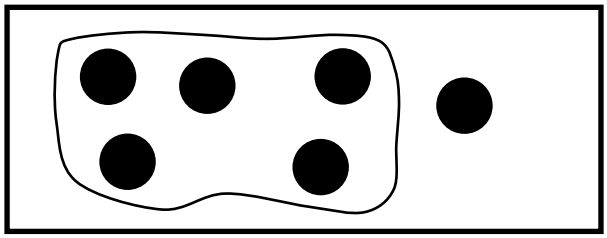

6

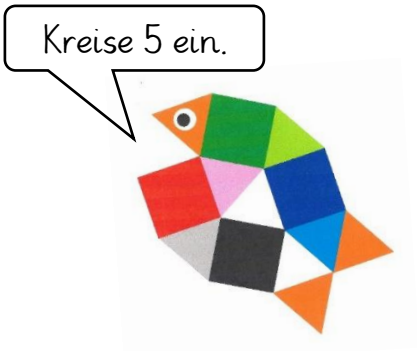

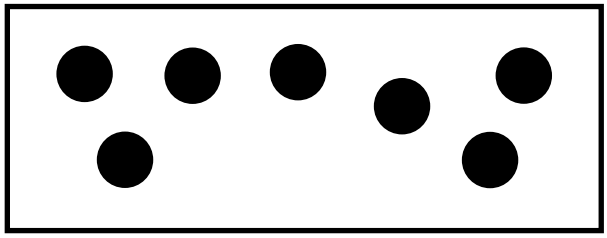

___

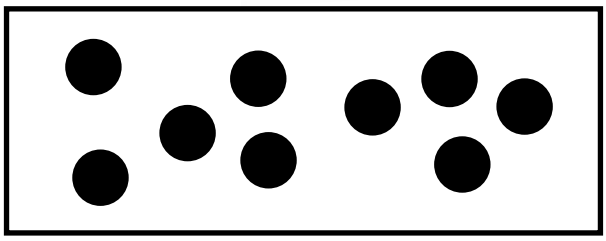

___

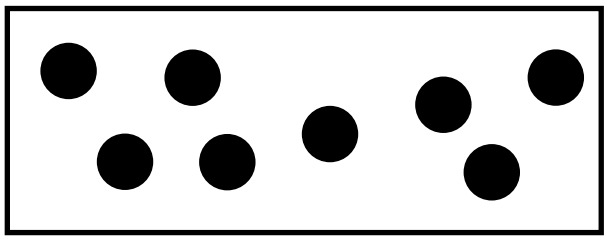

___

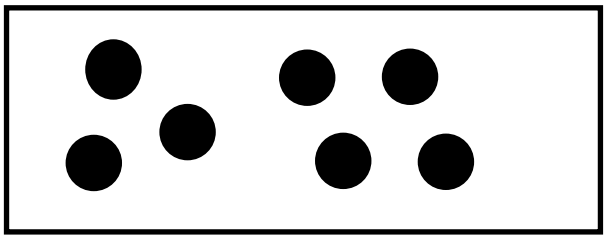

___

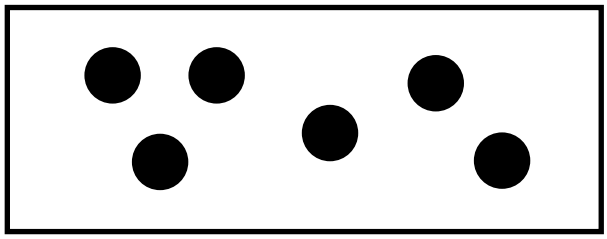

___

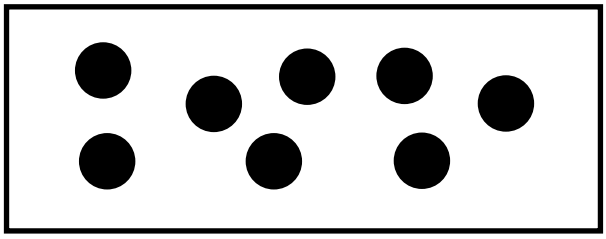

___

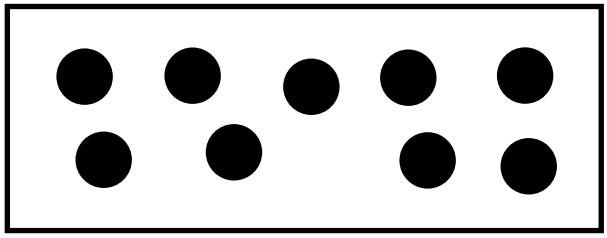

___

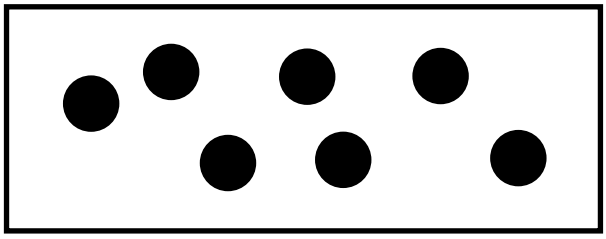

___

Zu diesem AB gibt es ein passendes Lernvideo. Schaue doch mal rein. Ich bin auch dabei.

Name: _____ Datum: _____

Bündeln: Wie viele sind es?

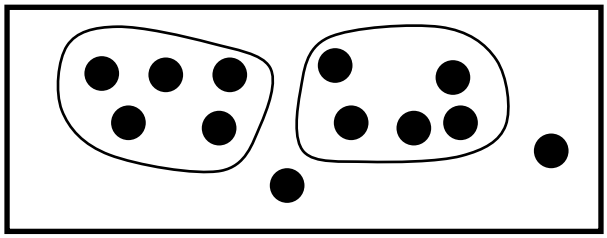

12

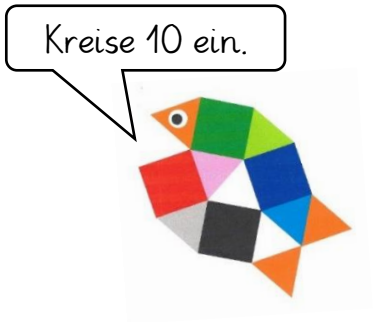

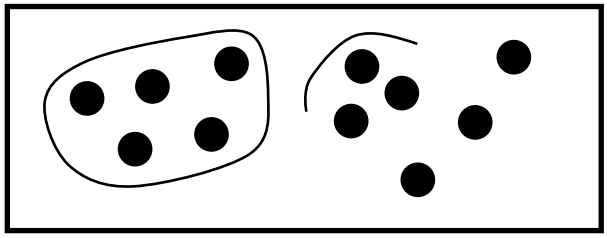

___

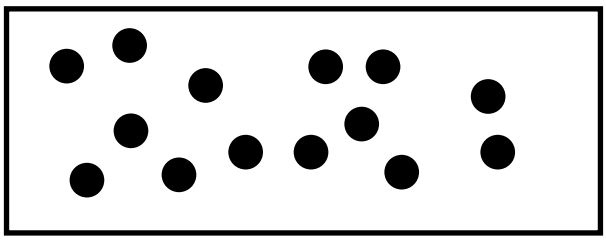

___

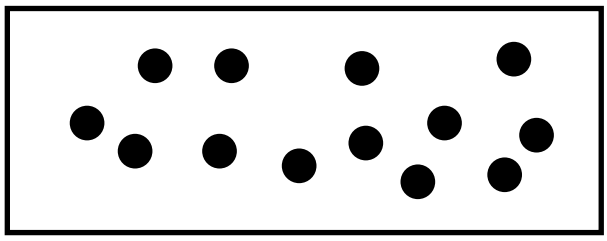

___

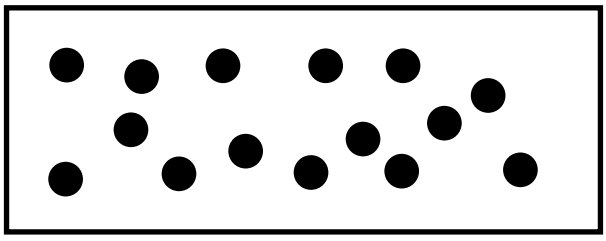

___

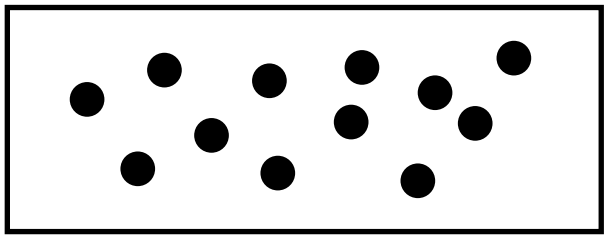

___

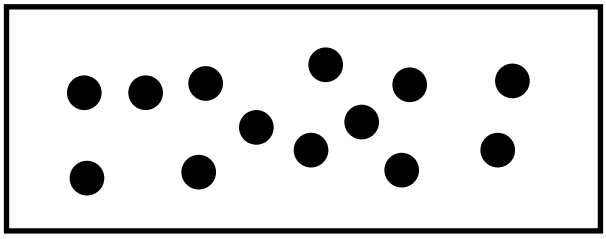

___

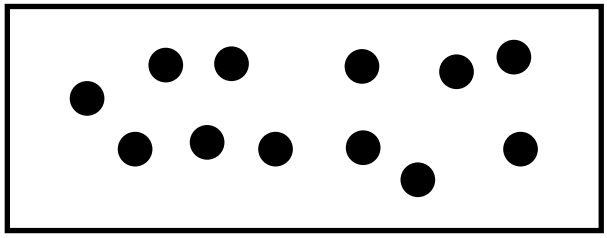

___

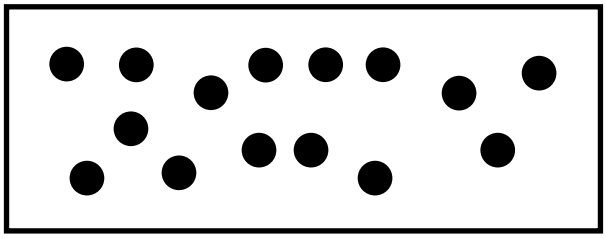

___

Zu diesem AB gibt es ein passendes Lernvideo. Schaue doch mal rein. Ich bin auch dabei.

Name: _____ Datum: _____

Bündeln: Wie viele sind es?

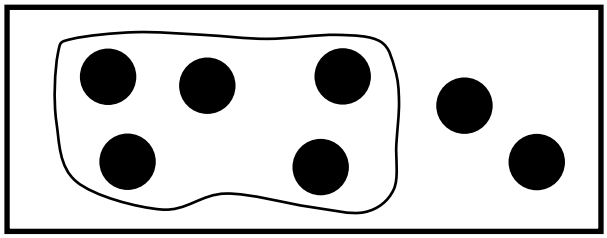

5 + 2 = __

Kreise 5 ein.

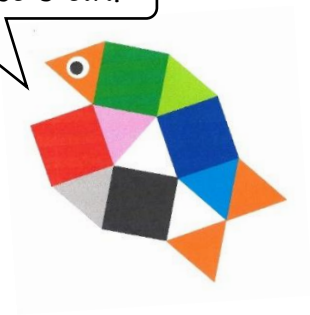

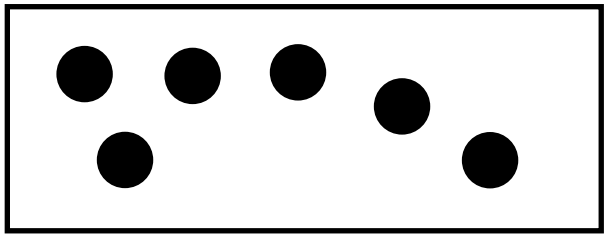

5 + __ = __

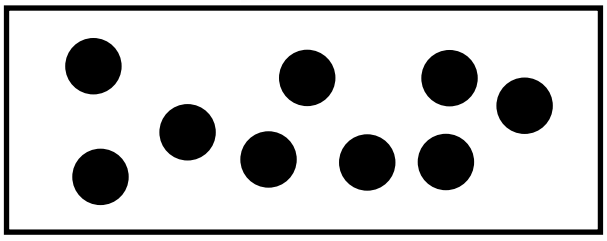

5 + __ = __

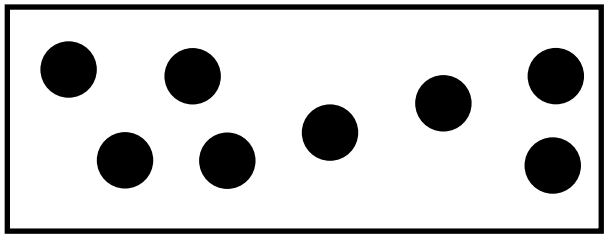

5 + __ = __

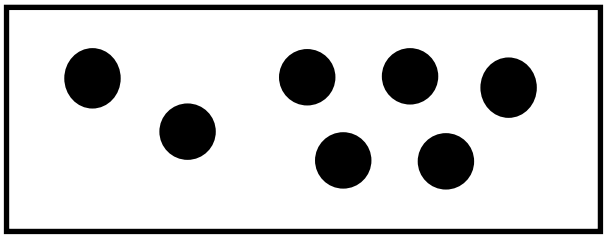

5 + __ = __

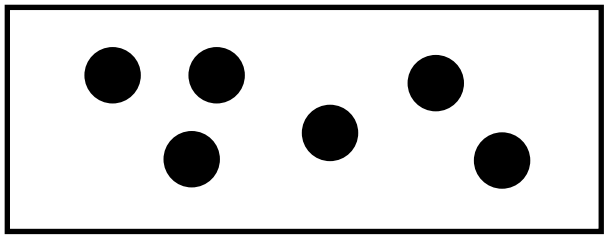

5 + __ = __

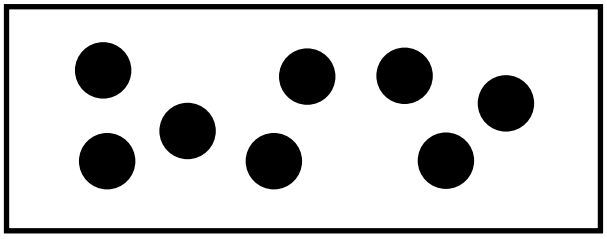

5 + __ = __

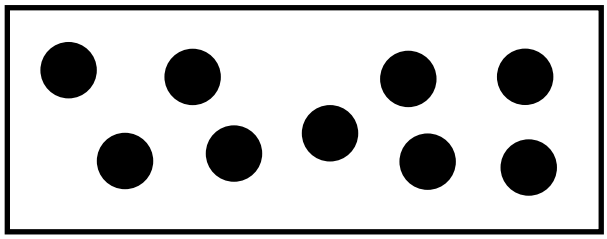

5 + __ = __

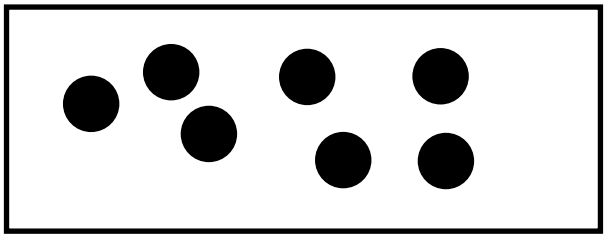

5 + __ = __

Zu diesem AB gibt es ein passendes Lernvideo. Schaue doch mal rein. Ich bin auch dabei.

Name: _____ Datum: _____

Bündeln: Wie viele sind es?

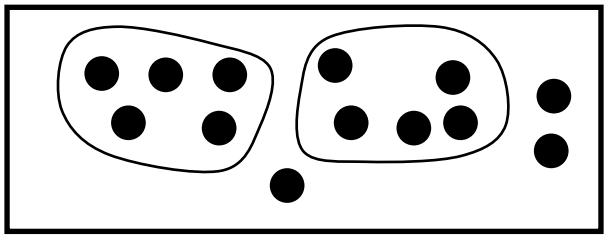

10 + 3 = __

Kreise 10 ein.

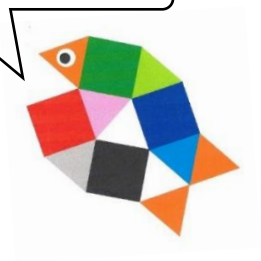

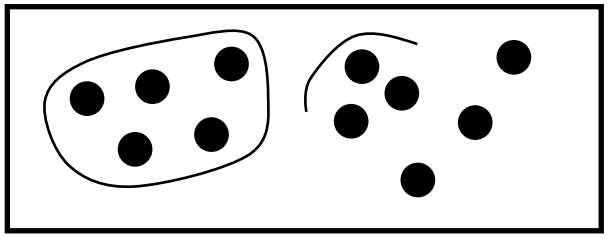

10 + __ = __

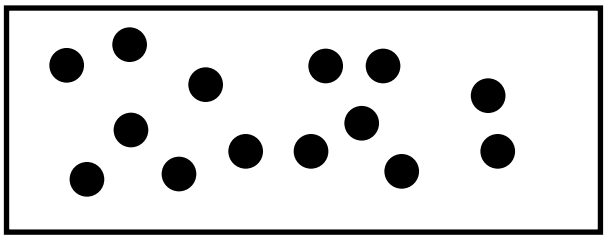

10 + __ = __

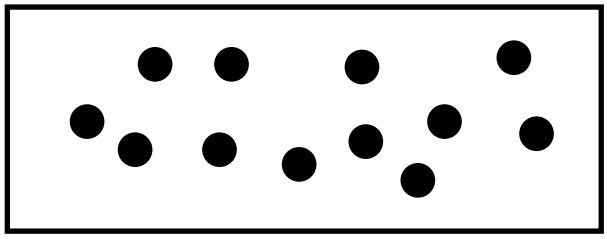

10 + __ = __

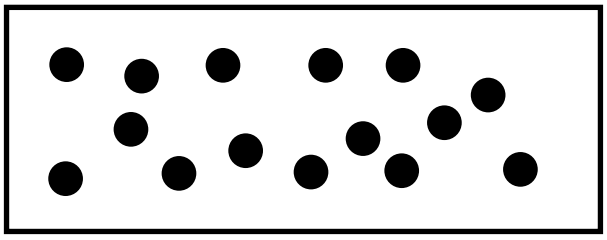

10 + __ = __

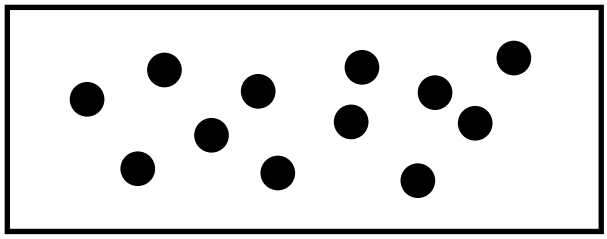

10 + __ = __

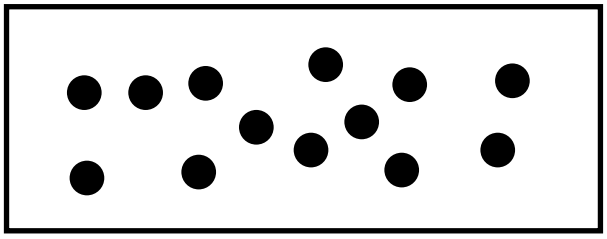

10 + __ = __

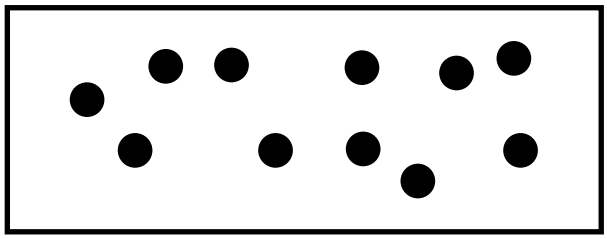

10 + __ = __

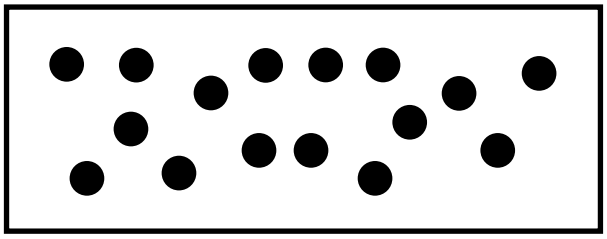

10 + __ = __

Zu diesem AB gibt es ein passendes Lernvideo. Schaue doch mal rein. Ich bin auch dabei.